







Plus- en minsommen

t/m 10



Plus- en minsommen

t/m 10

$10 - 3 =$



$2 + 3 =$



$6 - 2 =$




$4 + \dots = 10$



$5 - 1 =$









$6 + \dots = 10$



Plus- en minsommen

t/m 10




Plus- en minsommen

t/m 10

$$10 - \dots = 4$$




$$3 + 5 =$$



$$8 - 5 =$$



$$2 + \dots = 6$$



$$7 - 3 =$$









$$4 + \dots = 8$$



Plus- en minsommen

t/m 10




Plus- en minsommen

t/m 10

$$9 - 4 =$$




$$6 + 3 =$$



$$4 - 2 =$$



$$3 + \dots = 8$$



$$7 - 5 =$$



$$1 + \dots = 7$$



Plus- en minsommen

t/m 10

Gemaakt door: _____

